Estimating Distance (American) Name:

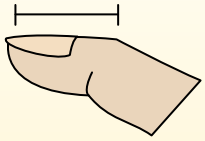

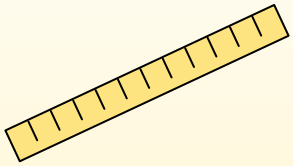

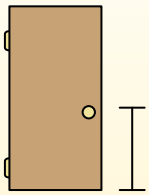

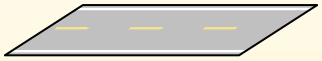

Determine which letter best represents the length / height.

Inch (in)	Foot (ft)	Yard (yd)	Mile (mi)
An inch is about the distance of the last joint of your finger.	A foot is 12 inches. The length of a ruler.	1 yard is the same as 3 feet. From the floor to a door knob is about 1 yard.	A mile is 5,280 feet. Most major roads are at least a mile long.

1)

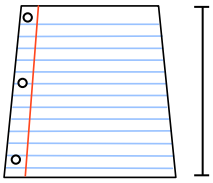

Notebook Paper
A. 6 inches
B. 11 inches
C. 1 yard
D. 2 feet

2)

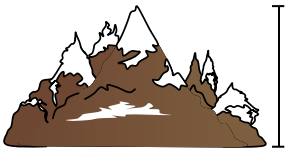

Mountain
A. 20 feet
B. 2 miles
C. 300 inches
D. 10 yards

3)

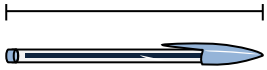

Pen
A. 5 yards
B. 12 inches
C. 5 inches
D. 1 foot

4)

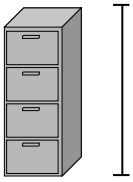

FileCabinet
A. 1 foot
B. 2 feet
C. 5 feet
D. 11 inches

5)

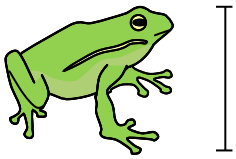

Frog
A. 1 foot
B. 2 feet
C. 3 inches
D. 9 inches

6)

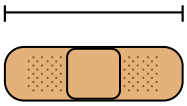

Bandage
A. 3 inches
B. 2 miles
C. 2 feet
D. 1 yard

7)

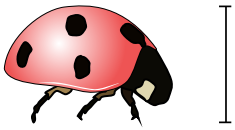

Bug
A. 3 yards
B. 1 inch
C. 1 foot
D. 3 inches

8)

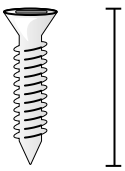

Screw
A. 1 inch
B. 10 inches
C. 8 inches
D. 1 yard

9)

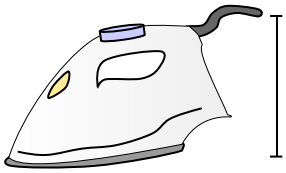

Clothes Iron
A. 15 inches
B. 6 inches
C. 2 feet
D. 8 feet

Answers

1. _____
2. _____
3. _____
4. _____
5. _____
6. _____
7. _____
8. _____
9. _____

1-9	89	78	67	56	44	33	22	11	0

Estimating Distance (American) Name: **Answer Key**

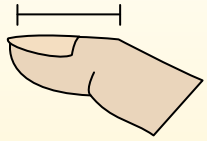

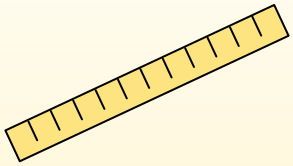

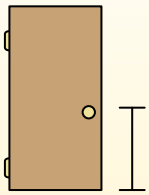

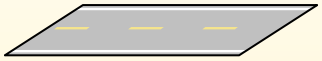

Determine which letter best represents the length / height.

Inch (in)	Foot (ft)	Yard (yd)	Mile (mi)
An inch is about the distance of the last joint of your finger.	A foot is 12 inches. The length of a ruler.	1 yard is the same as 3 feet. From the floor to a door knob is about 1 yard.	A mile is 5,280 feet. Most major roads are at least a mile long.

1)

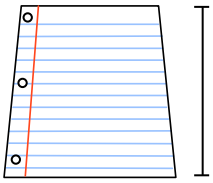

Notebook Paper
A. 6 inches
B. 11 inches
C. 1 yard
D. 2 feet

2)

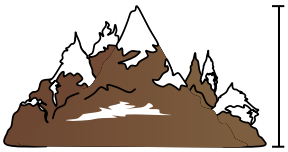

Mountain
A. 20 feet
B. 2 miles
C. 300 inches
D. 10 yards

3)

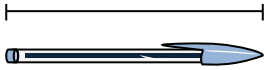

Pen
A. 5 yards
B. 12 inches
C. 5 inches
D. 1 foot

4)

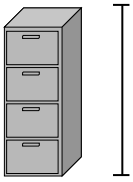

FileCabinet
A. 1 foot
B. 2 feet
C. 5 feet
D. 11 inches

5)

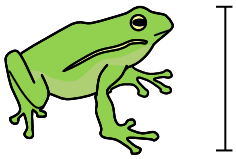

Frog
A. 1 foot
B. 2 feet
C. 3 inches
D. 9 inches

6)

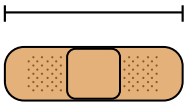

Bandage
A. 3 inches
B. 2 miles
C. 2 feet
D. 1 yard

7)

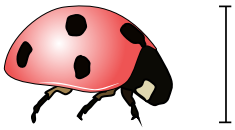

Bug
A. 3 yards
B. 1 inch
C. 1 foot
D. 3 inches

8)

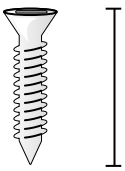

Screw
A. 1 inch
B. 10 inches
C. 8 inches
D. 1 yard

9)

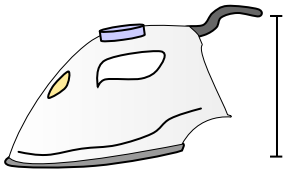

Clothes Iron
A. 15 inches
B. 6 inches
C. 2 feet
D. 8 feet

Answers

1. B
2. B
3. C
4. C
5. C
6. A
7. B
8. A
9. B

1-9	89	78	67	56	44	33	22	11	0